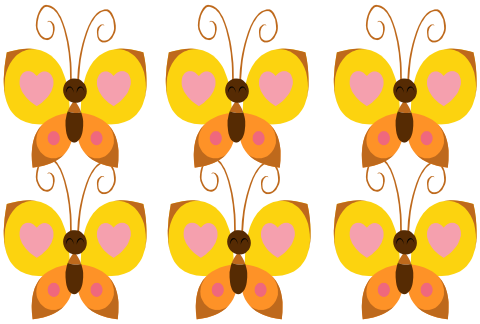

Solve the subtraction calculations by crossing off the pictures you take away.

6 – 4 =

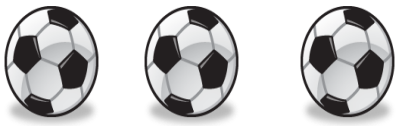

3 – 1 =

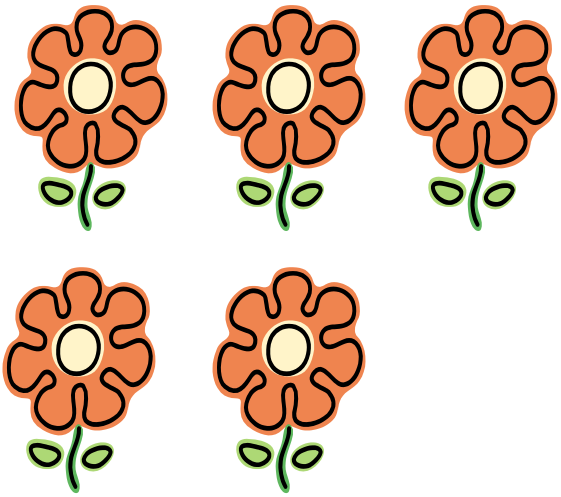

5 – 3 =

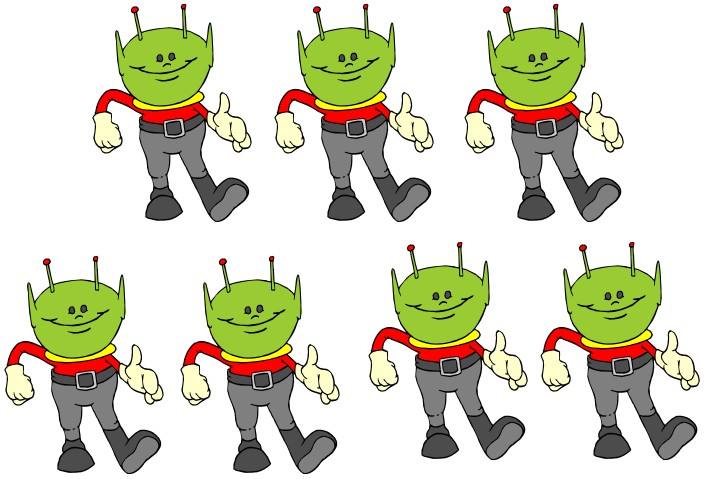

7 – 3 =

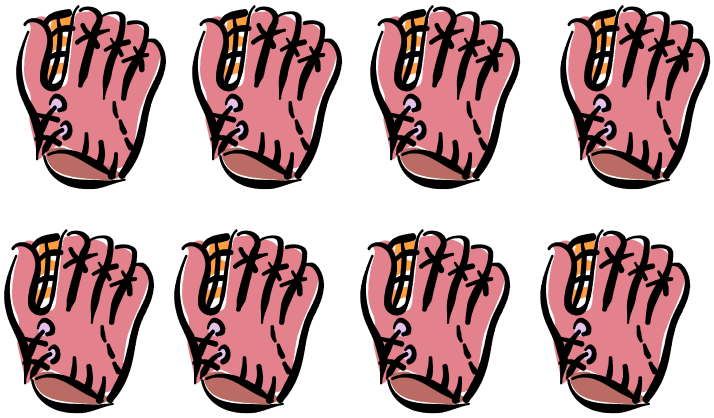

8 – 6 =

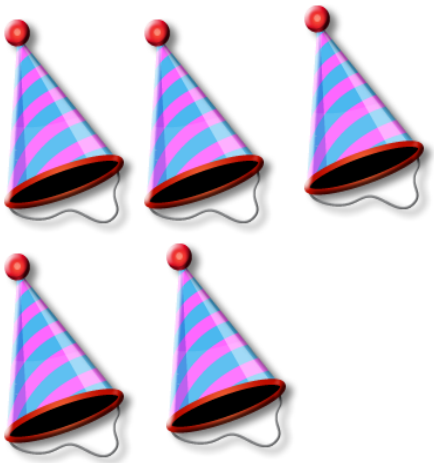

5 – 0 =